Date: _____

Leggy Ladybugs

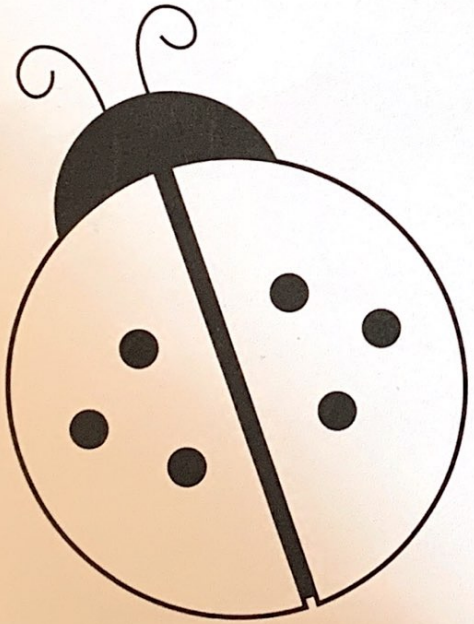

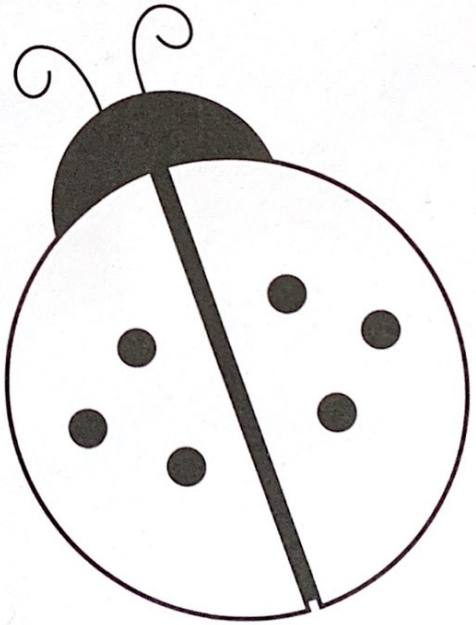

Draw 6 legs on each ladybug. How many legs are there in all?

Copyright © PreKinders.com | Reproducible for classroom use

Date: _____

Caterpillar Crawl

Draw 2 caterpillars the same length.

Copyright © PreKinders.com | Reproducible for classroom use

Date: _____

Butterfly Life Cycle

There were 11 caterpillars. Five 5 turned into butterflies. How many were still caterpillars?

Copyright © PreKinders.com | Reproducible for classroom use

Part-Part-Whole

This is how I see the number 3.

Name:_____

Directions: Circle the way that you see the dots for the number three. Then fill in the number bond.

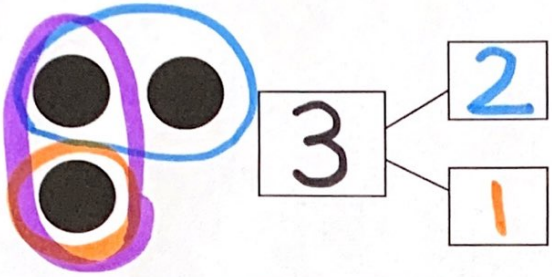

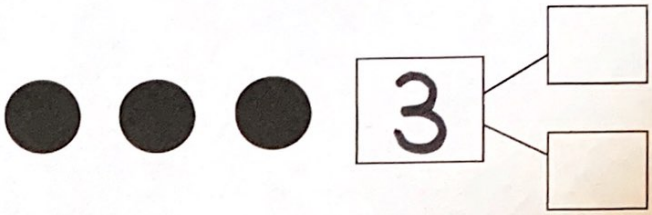

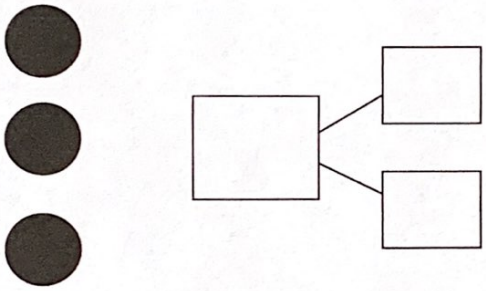

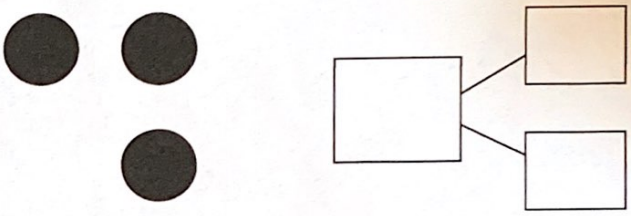

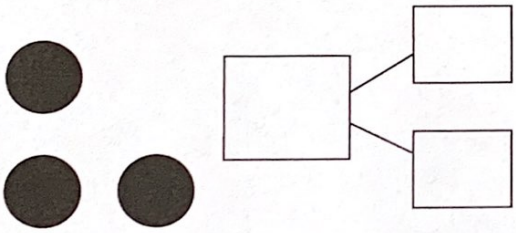

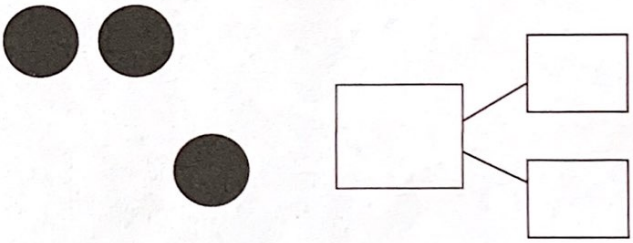

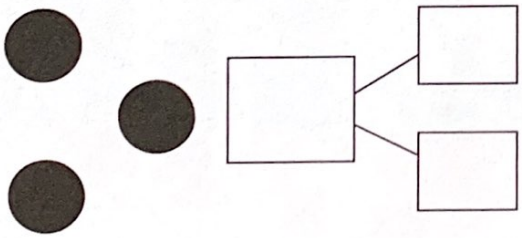

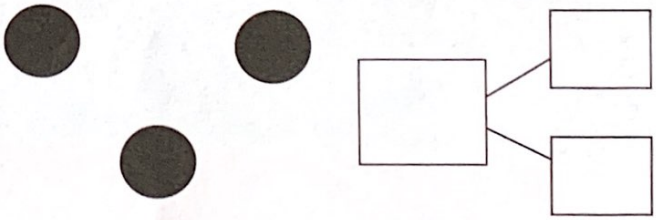

© 2014 Emily Hutchison

Part-Part-Whole

This is how I see the number 4.

Name: _____

Directions: Circle the way that you see the dots for the number four. Then fill in the number bond

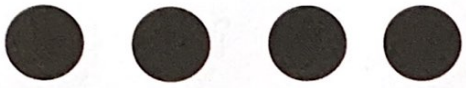

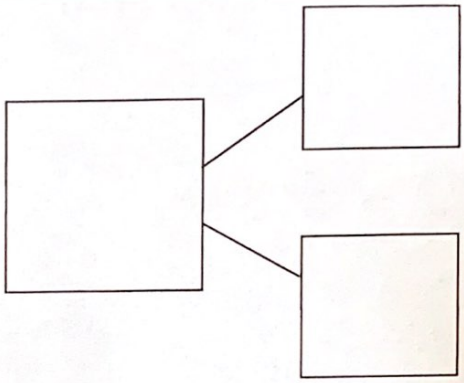

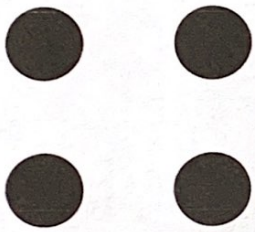

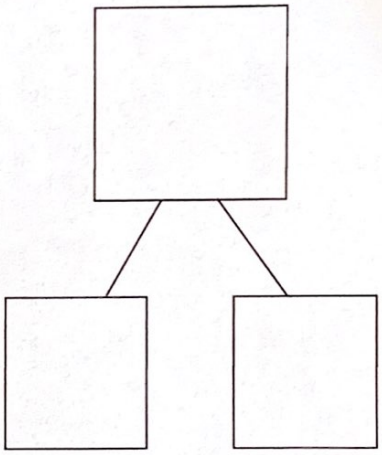

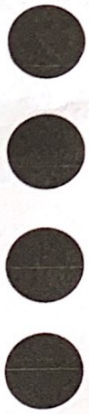

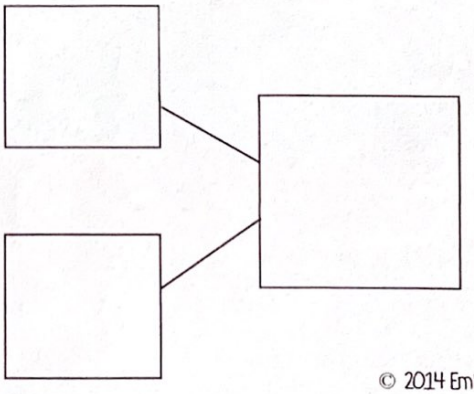

© 2014 Emily Hutchison